GCSE – Mathematics
Topic: Transformation of graphs and function notation

Tier: Higher

Grade: A* / A

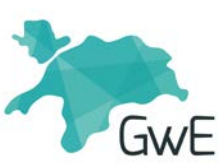

Starter: Sketch the graph of graph

a. y = x

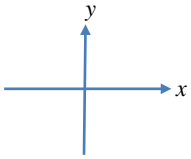

b.

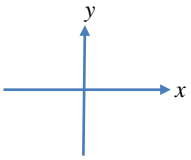

$y = x^2$

c.

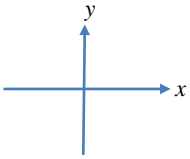

$y = x^3$

Top Tips!

Learn the following rules.

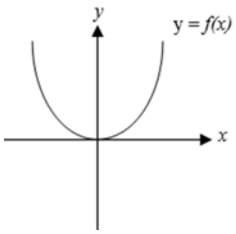

1. y = -f(x) Reflect in x-axis
2. y = 4f(x) Steeper (narrower)
3. y = ½f(x) Less Steep (wider)
4. y = f(x) ± 4 No brackets up or down ↕
5. y = f(x ± 4) Brackets left or right **opposite** ↔

Skills:

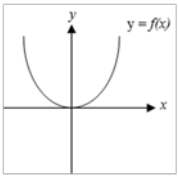

Find the matching pairs, for y =f(x) below

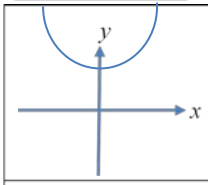	y = f(x – 3)
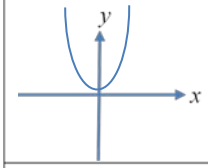	y= f(x) + 4
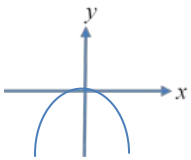	y = 2f(x)
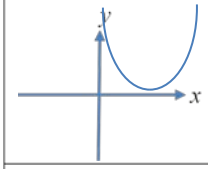	y = -f(x)
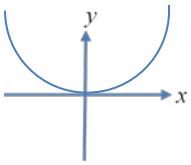	Y = ½f(x)

Examination Question:

2012 November Linear P1 Higher Qu 14

a.

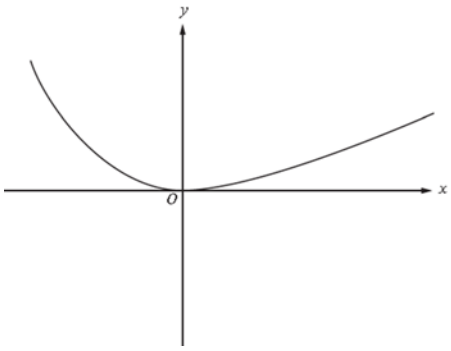

The diagram shows a sketch of $y = f(x)$.
On the same diagram, sketch the curve $y = f(x - 2)$.
Mark clearly the coordinates of the point where this curve touches an axis. [2]

b.

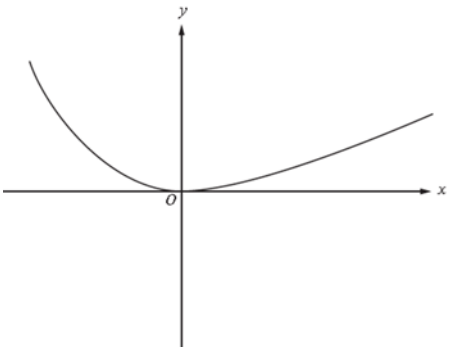

The diagram shows another sketch of $y = f(x)$.
On the same diagram, sketch the curve $y = -f(x) + 3$.
Mark clearly the coordinates of the point where this curve meets the y-axis. [3]

Assessment for Learning

Video / QR code

GCSE – Mathematics
Topic: Transformation of graphs and function notation

Tier: Higher

Grade: A* / A

GwE

Starter: Sketch the following graphs:

d.

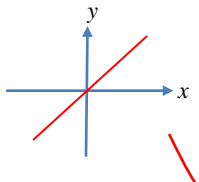

$y = x$

e.

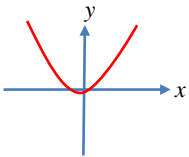

$y = x^2$

f.

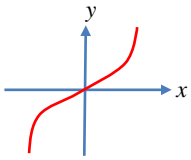

$y = x^3$

Top Tips!

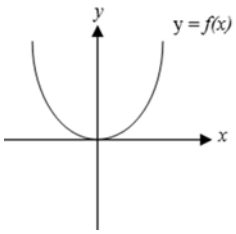

Learn the following rules.

6. $y = -f(x)$ Reflect in x-axis
7. $y = 4f(x)$ Steeper (narrower)
8. $y = ½f(x)$ Less Steep (wider)
9. $y = f(x) \pm 4$ No brackets up or down ↕
10. $y = f(x \pm 4)$ Brackets left or right **opposite** ↔

Skills:

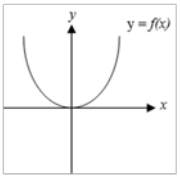

Find the matching pairs, for y =f(x) below

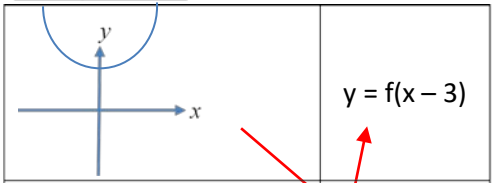	y = f(x – 3)
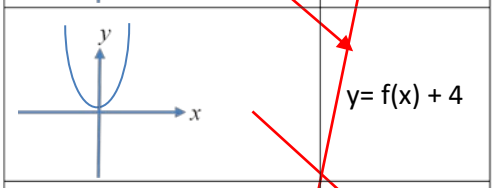	y= f(x) + 4
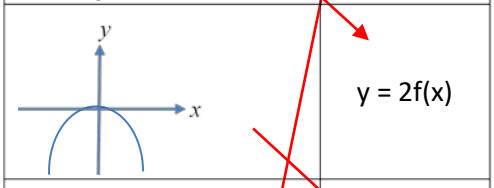	y = 2f(x)
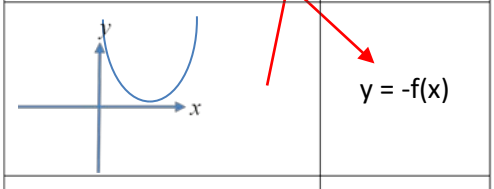	y = -f(x)
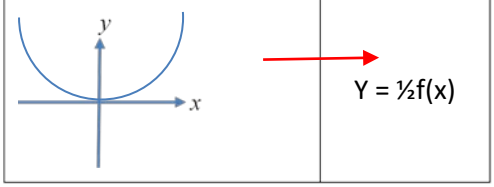	Y = ½f(x)

Examination Question:

2012 November Linear P1 Higher Qu 14

a.

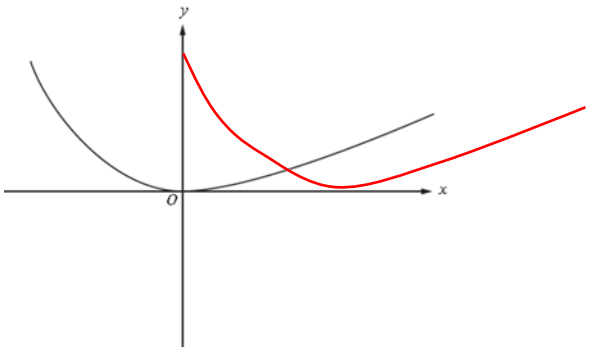

The diagram shows a sketch of $y = f(x)$.
On the same diagram, sketch the curve $y = f(x – 2)$.
Mark clearly the coordinates of the point where this curve touches an axis. [2]

b.

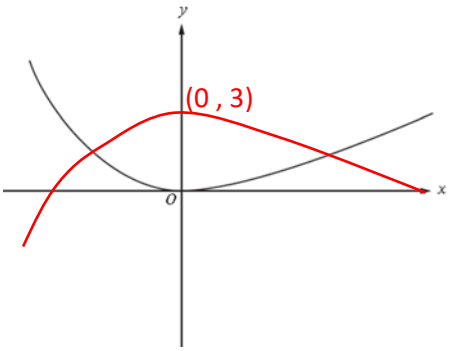

The diagram shows another sketch of $y = f(x)$.
On the same diagram, sketch the curve $y = – f(x) + 3$.
Mark clearly the coordinates of the point where this curve meets the y-axis. [3]

Assessment for Learning

Video / QR code

GwE